Answers – T&S PRACTICE #1 (PIANO)

CSMTA Achievement Day Name : _____ Teacher code: _____

Terms&Signs Prep A Practice 1 Piano   Score : _____ / 100

1. Circle the correct names. (7x6pts=42)

a. 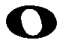 whole note half note

b. 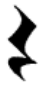 quarter rest quarter note

c. *p* forte piano

d. 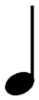 quarter note half note

e. *f* forte piano

f. 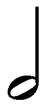 quarter note half note

g. 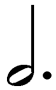 dotted quarter note dotted half note

2.

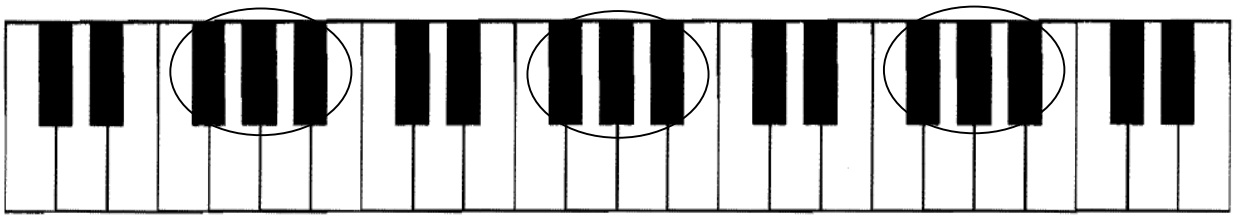

Circle all the groups of **3 black keys**. (3x6pts=18)

Copyright © 2014 by Colorado State Music Teachers Association

Answers – T&S PRACTICE #1 (PIANO)

3.

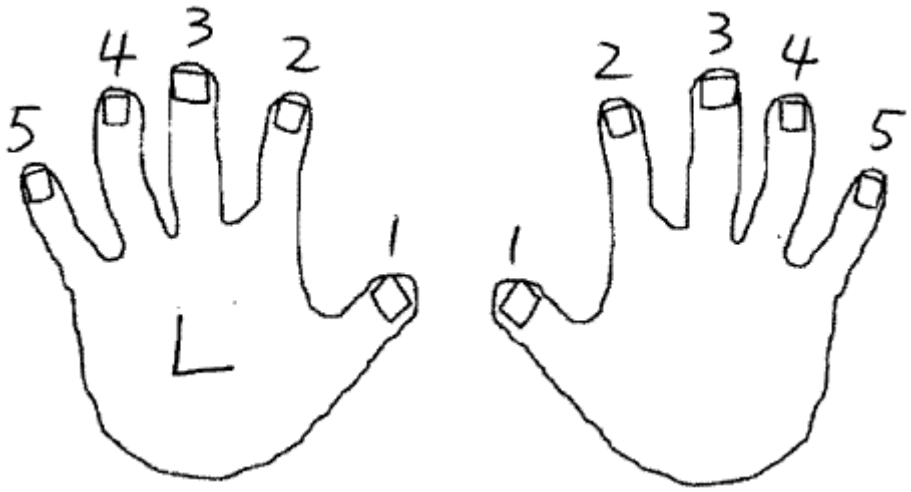

Write the finger number above each finger. (11x2pts=22)
   Mark left hand with "L."

4. What does ***f*** mean? Circle the correct answer. Loud Soft (4)

5.

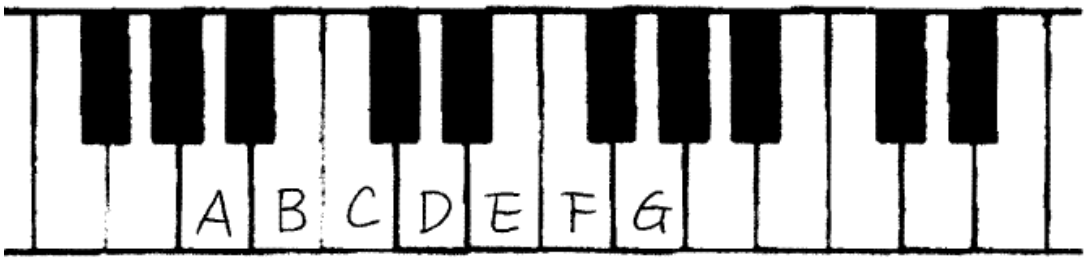

Write the musical alphabet once on the keyboard. (7x2pts=14)

Copyright © 2014 by Colorado State Music Teachers Association

Answers – T&S PRACTICE #1 (PIANO)

CSMTA Achievement Day Name : _____ Teacher code: _____

Terms&Signs Prep B Practice 1 Piano   Score : _____ / 100

1. Circle the correct answer. (9x6pts=54)

a. 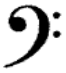 treble clef **bass clef**

b. 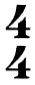 speed signature **time signature**

c. 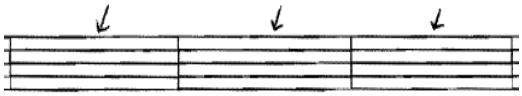 box **measure**

d. 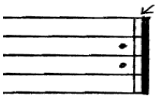 double bar line **repeat sign**

e. 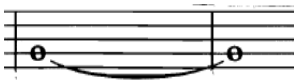 slur **tie**

f. 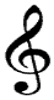 **treble clef** bass clef

g. 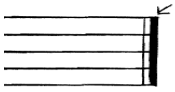 repeat sign **double bar line**

h. 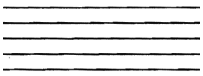 **staff** double bar

i. 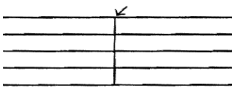 **bar line** double bar line

Copyright © 2014 by Colorado State Music Teachers Association

Answers – T&S PRACTICE #1 (PIANO)

2.

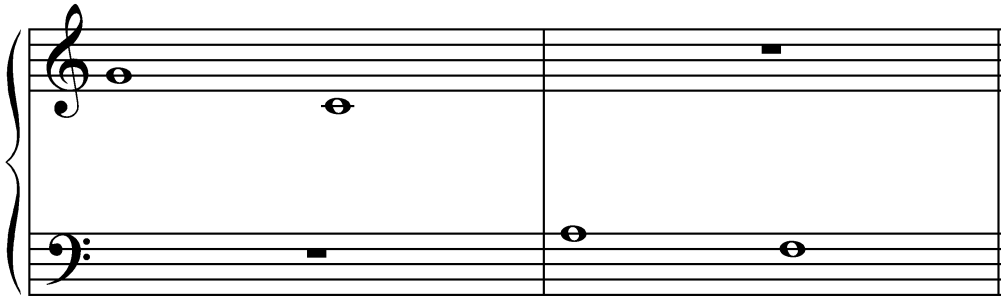

Name these notes. (4x6pts=24)

__G___ __C__ __A___ __F___

3. Tie or Slur ? Circle one. (2x5pts=10)

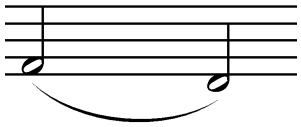

Tie Slur

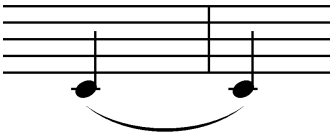

Tie Slur

4. Fill in the blank. (2x6pts=12)

The staff has __5___ lines and __4___ spaces.

Copyright © 2014 by Colorado State Music Teachers Association

Answers – T&S PRACTICE #1 (PIANO)

CSMTA Achievement Day Name : _____ Teacher code: _____

Terms&Signs Level 1 Practice 1 Piano Page 1 of 2 Score : _____ / 100

1.

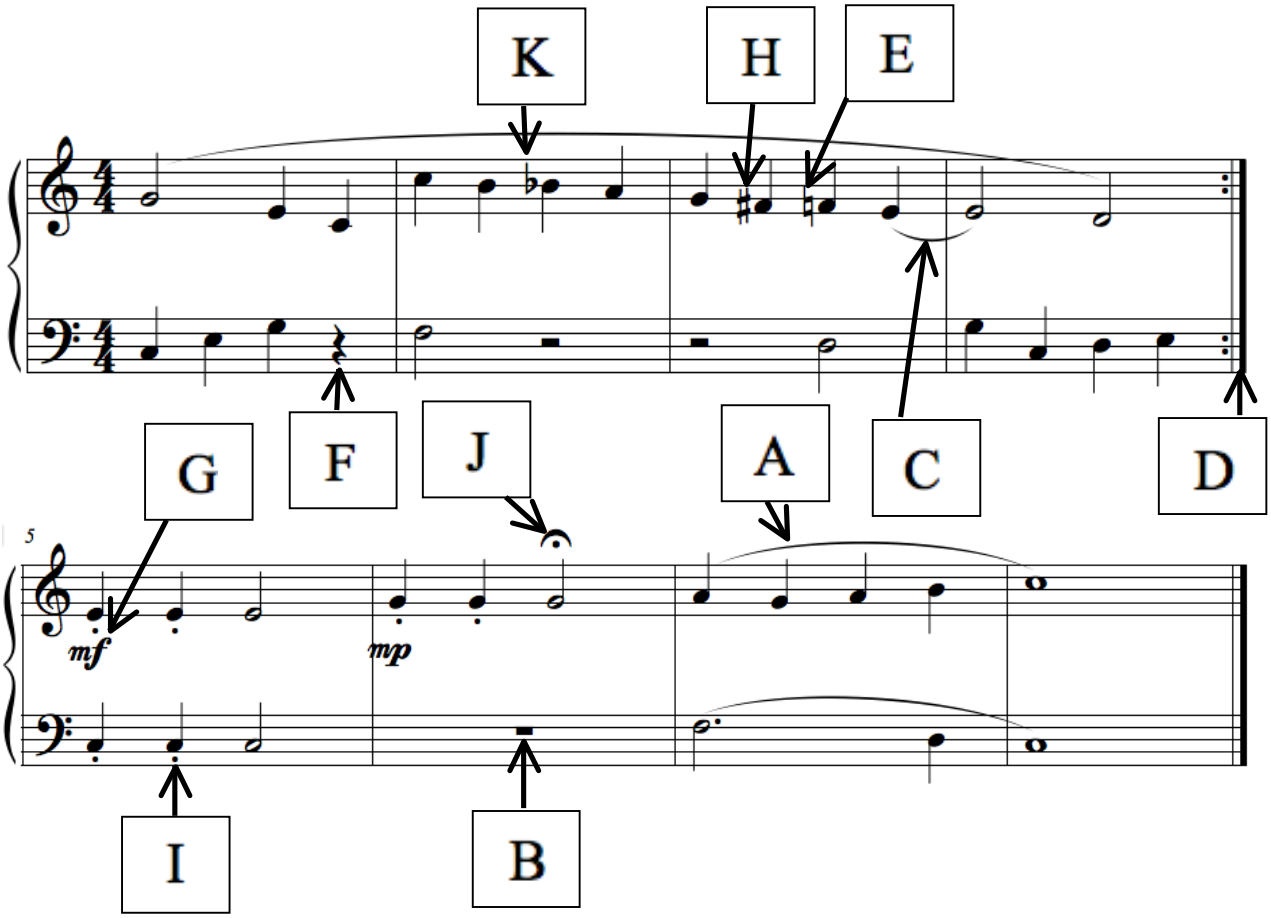

Write the correct letter to match the correct name to the symbol. (11x4pts=44)

_____

A. Slur	E. Natural	I. Staccato
B. Whole rest	F. Quarter rest	J. Fermata
C. Tie	G. Mezzo forte	K. Flat
D. Repeat sign	H. Sharp	

2. Circle one answer in each parenthesis. (2x4pts=8)

A half step is a distance from one key to the (nearest farthest) key on the keyboard.
A whole step is (two three) half steps.

Copyright © 2014 by Colorado State Music Teachers Association

Answers – T&S PRACTICE #1 (PIANO)

3. Match the meanings to the symbols. (6x4pts=24)

___D____ play detached

___C____ lower a half step

___F____ moderately loud

___E____ raise a half step

___B____ play smoothly connected

___A____ a pause, or hold

A. 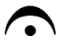

B. 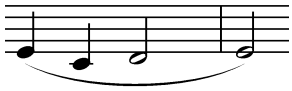

C. 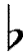

D. 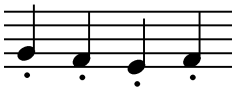

E. 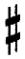

F. ***mf***

4. Draw a bass clef. (4)

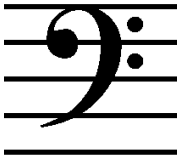

←Correct - Two dots catch F line.

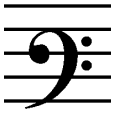

←not correct

5.

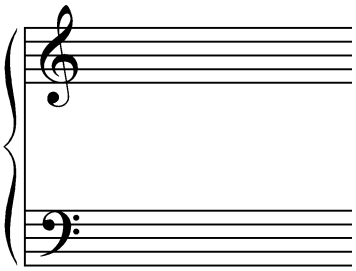

When two staves are connected together as shown on the right, what is it called? Circle one answer. (4)

Double staff Grand staff

6. Write ***f*** ***mp*** ***p*** ***mf*** in the order of softest to loudest. (4x4pts=16)

___***p***____ ___***mp***____ ___***mf***____ ___***f***____

softest ←----------→loudest

Copyright © 2014 by Colorado State Music Teachers Association

Answers – T&S PRACTICE #1 (PIANO)

CSMTA Achievement Day Name : _____ Teacher code: _____

Terms&Signs Level 2 Practice 1 Piano Score : _____ / 100

1. Which of the two tempo markings below is faster? Circle one. (3)

Andante ***Allegro***

2. Match the terms with the definitions or symbols. (11x3pts=33)

__B____ phrase	A. a walking speed
__F____ Allegro	B. a musical sentence
__A____ Andante	C. distance between two notes
__G____ accidentals	D. 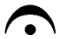
__H____ triad or chord	E. speed of music
__K____ dynamic signs	F. lively and quickly
__E____ tempo	G. 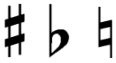
__C____ interval	H. 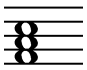
__J____ legato	I. 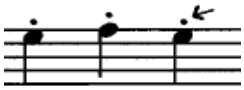
__D____ fermata	J. play smoothly connected
__I____ staccato	K. they indicate the volume of music

3.

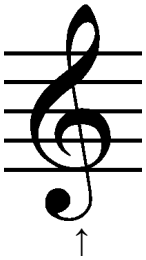

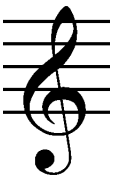

Draw a treble clef and a bass clef. (2x4pts=8)

←not correct

*Correct - The swirl fits in bottom half of staff.
The swirl touches the middle line and the bottom line.

treble clef

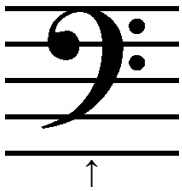

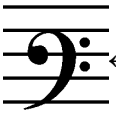

←not correct

*Correct – Two dots catch F line.

bass clef

Copyright © 2014 by Colorado State Music Teachers Association

Answers – T&S PRACTICE #1 (PIANO)

4. For each sign and symbol, choose the correct name from below. (8x4pts=32)

a. 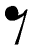 __A___

d. *rit.* __H____

g. 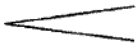 __B____

b. ***pp*** __D___

e. > or ^ __C____

h. __G____

c. ***ff*** __E___

f. 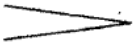 __F____

A. eighth rest
B. crescendo
C. accent
D. pianissimo
E. fortissimo
F. diminuendo
G. tenuto
H. ritardando

5. For each sign and symbol, choose the correct meaning from below. (8x3pts=24)

a. 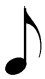 __A___

d. *rit.* __C____

g. 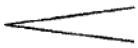 __G____

b. 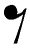 __E___

e. > or ^ __B____

h. __H___

c. ***ff*** __F____

f. 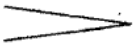 __D____

A. half of a quarter note
B. stress, or play louder
C. gradually slow down
D. gradually softer
E. half of a quarter rest
F. very loud
G. gradually louder
H. hold for full value

Copyright © 2014 by Colorado State Music Teachers Association

Answers – T&S PRACTICE #1 (PIANO)

CSMTA Achievement Day Name : _____ Teacher code: _____

Terms&Signs Level 3 Practice 1 Piano Page 1 of 2 Score : _____ / 100

1. Circle the correct answer. (4x3pts=12)

   a. 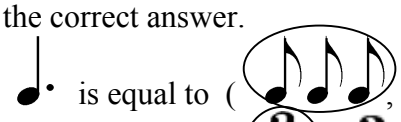 is equal to (, 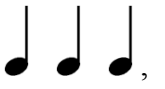 , 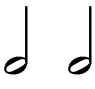).

   b. 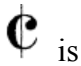 is same as (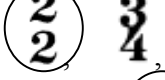 , 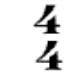 ,).

   c. 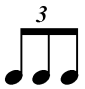 is equal to (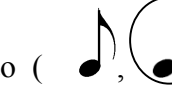 , 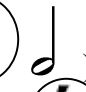 ,).

   d. 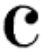 is same as (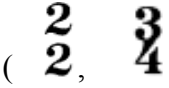 , 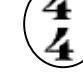 ,).

2. Match the terms with their definitions. (10x4pts=40)

   A. 4 consecutive notes with a pattern of whole step, whole step, half step
   B. A chord with the root on the bottom
   C. A scale with a pattern of 'whole-half-whole-whole-half-whole-whole'
   D. A scale with 5 notes
   E. Return to the beginning, and end at *Fine*
   F. Gradually softer
   G. Musical sentence
   H. Play one octave higher or lower than written
   I. A scale with a pattern of 'whole-whole-half-whole-whole-whole-half'
   J. A group of accidentals at the beginning of each system

   __H____ *8 va*
   __I____ major scale
   __G____ phrase
   __D____ pentascale
   __E____ *D.C. al Fine*
   __A____ tetrachord scale
   __J____ key signature
   __F____ decrescendo
   __B____ root position
   __C____ natural minor scale

3. Circle one correct answer in each parenthesis. (2x3pts=6)

   Each major key and its relative minor key share the same (time key) signature. The first note of the minor key is the (5th 6th) note of the major key.

Copyright © 2014 by Colorado State Music Teachers Association

Answers – T&S PRACTICE #1 (PIANO)

4. Match the signs with their names. (8x3pts=24)

__F____ 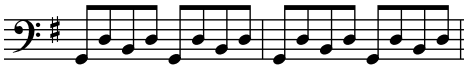

__A____ 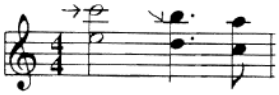

__H____ 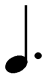

__E____ 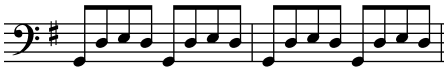

__D____ 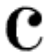

__G____ 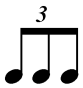

__C____ 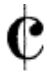

__B____ 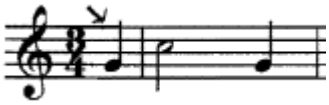

A. ledger line
B. upbeat
C. cut time (Alla breve)
D. common time
E. ostinato
F. Alberti bass
G. triplet
H. dotted quarter note

5. Match each tempo marking with its description. (A~D 4x3pts=12, order 3 no partial points, total 15)
Then write the tempo markings from slowest to fastest on the lines given.

__D____ Moderato
__A____ Allegretto
__B____ Andante
__C____ Adagio

A. more lively than Moderato
B. walking speed
C. at ease, slowly
D. medium tempo

__Adagio_____ ___Andante_____ ___Moderato_____ __Allegretto_____
slowest ←----------→ fastest

6. Which chord is the **major** chord? Circle A or B. (3)

A 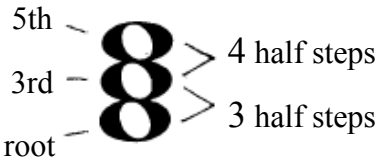

B 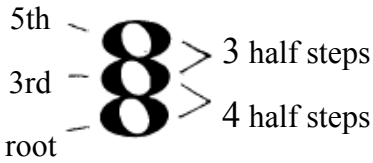

Copyright © 2014 by Colorado State Music Teachers Association

Answers – T&S PRACTICE #1 (PIANO)

CSMTA Achievement Day Name : _____ Teacher code: _____

Terms&Signs Level 4 Practice 1 Piano   Score : _____ / 100

1.

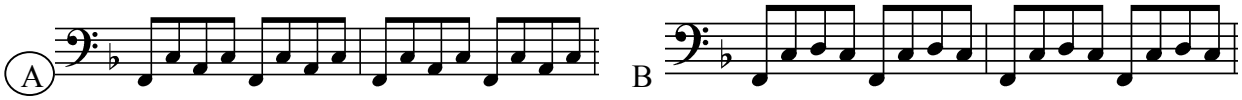

Which one of the following two examples is "Alberti bass" Circle A or B. (3)

2.

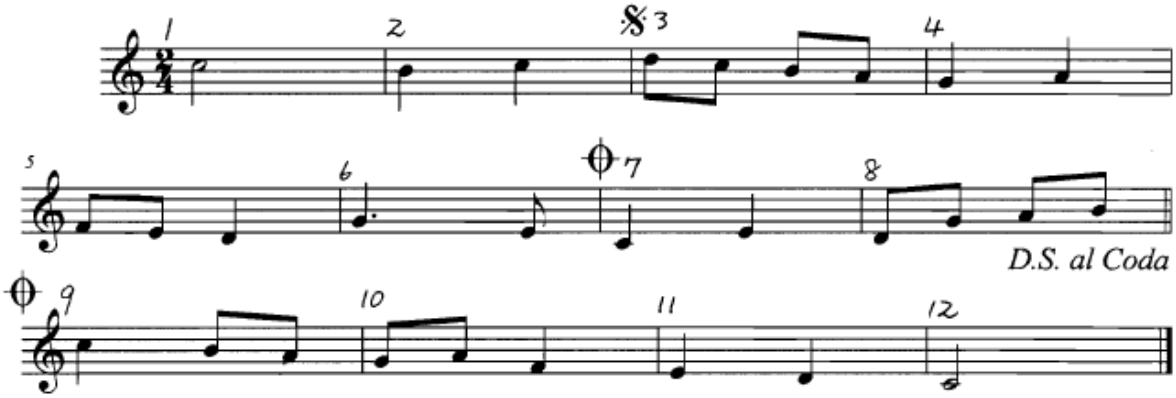

Write the measure numbers in the order in which they would be played in this piece. (5)

_1__ _2__ _3__ _4__ _5__ _6__ _7__ _8__ _3__ _4__ _5__

_6__ _9__ _10_ _11_ _12_

3. Match each term with its correct meaning, by writing the correct letter next to the term.(6x4pts=24)

A. A group of accidentals at the beginning of each system	__D___ transpose
B. To write a new piece	__C___ imitation
C. Restatement of a melody in different voices	__F___ root position
D. To play a composition in a different key	__E___ binary
E. Two part form (A-B)	__A___ key signature
F. A chord with the root on the bottom	__B___ compose

Copyright © 2014 by Colorado State Music Teachers Association

Answers – T&S PRACTICE #1 (PIANO)

4.

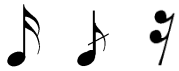

Draw the symbol and choose the meaning. (6x3pts=18)

	symbol	meaning
a. Sixteenth note	__𝅘𝅥𝅯__	__A____
b. Sixteenth rest	__𝄿__	__C____
c. Grace note	__𝄾__	__B____

Symbol choices

Meaning choices

A. four of these equal one quarter note

B. an ornament note that has little time value

C. four of these equal one quarter rest

5. Match each Italian word with its correct meaning. (7x4pts=28)

__A____a tempo	A. return to the original tempo
__D____dolce	B. little
__E____ simile	C. less motion
__F____ ottava (8va)	D. sweetly
__C____ meno mosso	E. continue in a same manner
__G____ coda	F. play one octave higher or lower than written
__B____ poco	G. ending

6. Match each tempo marking with its description. (2x3pts=6)

__B____ Andantino	A. quick, very lively
__A____ Vivace	B. a modification of "Andante"

7. Write the following tempo markings in the order of slowest to fastest. (4x4pts=16)

Vivace ***Allegro*** ***Moderato*** ***Adagio***

__Adagio_____ ___Moderato_____ ___Allegro_____ __Vivace_____

slowest ←----------→ fastest

Copyright © 2014 by Colorado State Music Teachers Association

Answers – T&S PRACTICE #1 (PIANO)

CSMTA Achievement Day Name : _____ Teacher code: _____

Terms&Signs Level 5 Practice 1 Piano   Score : _____ / 100

1. Write the following tempo markings in the order of slowest to fastest. (5x2pts=10)

Allegro ***Presto*** ***Andante*** ***Vivace*** ***Largo***

__Largo____ ___Andante_____ __Allegro_____ __Vivace_____ __Presto____

slowest ←----------→fastest

2. Match the following terms with definitions. (4x3pts=12)

__D____	inversion	A. A-B-A form (three part form)
__B____	improvise	B. making up pieces as you play
__C____	canon	C. each voice imitates the first voice
__A____	ternary	D. a chord not in root position

3.

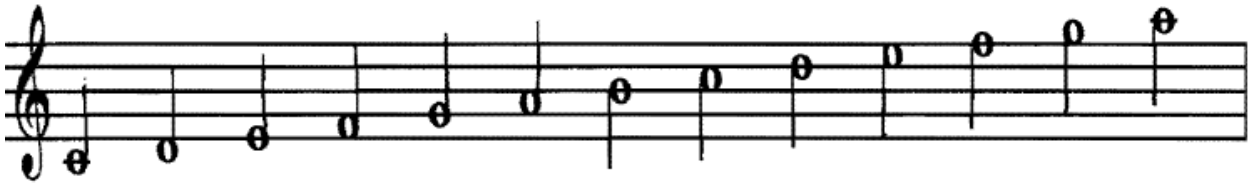

Draw a stem on every note. (3)

*When a note is on the middle line or higher, the stem goes down.

4.

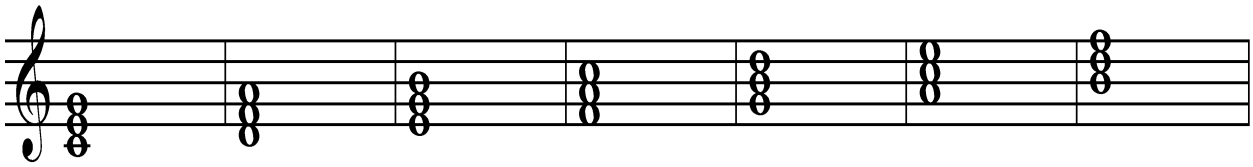

Write the name for the chord built on each scale degree (tonic, dominant, etc.). (13x3pts=39)
Write the Roman numerals underneath.

_tonic_____	super tonic____	_mediant___	sub dominant_	_dominant_	sub mediant___	leading tone____
_I___	_ii__	_iii_	_IV__	_V___	_vi__	vii°

Copyright © 2014 by Colorado State Music Teachers Association

Answers – T&S PRACTICE #1 (PIANO)

5. Choose the definition for each tempo marking. (3x3pts=9)

A. very fast, rapid	__B____ Vivace
B. quick, very lively	__A____ Presto
C. very broad and slow	__C____ Largo

6. What is the name of a form in two parts (A-B)? __binary (form)_____ (3)

7. Match the meanings of the following Italian words. (8x3pts=24)

__C____ e	A. a
__H____ con	B. gradually faster
__G____ poco a poco	C. and
__E____ ***fp*** (forte piano)	D. in a singing manner
__F____ maestoso	E. loud followed by soft
__B____ accelerando	F. majestic, stately
__A____ un	G. little by little
__D____ cantabile	H. with

Copyright © 2014 by Colorado State Music Teachers Association

Answers – T&S PRACTICE #1 (PIANO)

CSMTA Achievement Day Name : _____ Teacher code: _____

Terms&Signs Level 6 Practice 1 Piano Page 1 of 2 Score : _____ 100

1.

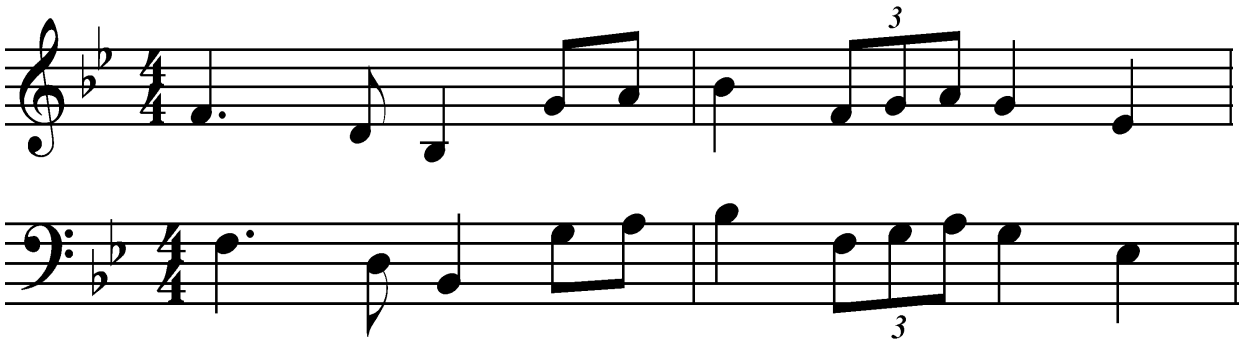

Write this melody one octave lower in the bass clef. The first note is given. (2x3pts each m.=6)

2. Match the meanings of the following words. (9x4pts=36)

__C____	con brio	A. always
__B____	subito	B. suddenly
__A____	sempre	C. with vivacity
__I_____	segue	D. sudden emphasis, special stress
__E____	con moto	E. with motion
__D____	***sfz*** (sforzando)	F. one string, use the soft pedal
__H____	con spirito	G. played in a secretive, mysterious way
__F____	una corda	H. with spirit, spiritedly
__G____	misterioso	I. follows, continue immediately

3.

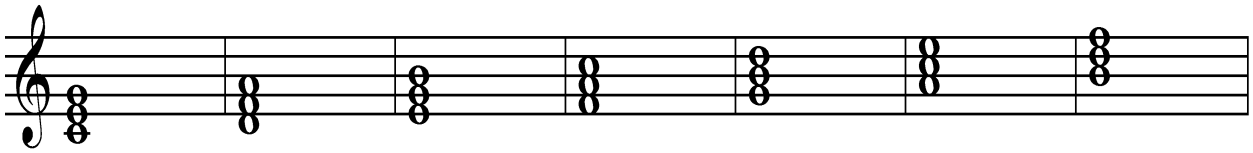

Write the missing name and Roman numerals. (7x3pts=21)

tonic	super _tonic____	mediant	sub dominant	_dominant_	sub mediant	leading _tone____
I	__ii___	_iii___	__IV___	__V____	vi	vii°

4. What is the structure of a rondo form? Choose one answer. __c___ (3)

a. A-B-A b. A-A-B-B c. A-B-A-C-A-B-A d. A-B-C-A-B-C

Copyright © 2014 by Colorado State Music Teachers Association

Answers – T&S PRACTICE #1 (PIANO)

5. Choose the correct description for each tempo marking. (4x4pts=16)

a. Presto __B____	A. a very slow tempo
b. Grave _C_____	B. very fast, rapid
c. Lento __A____	C. slow, serious, solemn
d. Larghetto __D____	D. slightly faster than largo

6. Which musical example has the syncopation? Circle A or B. (3)

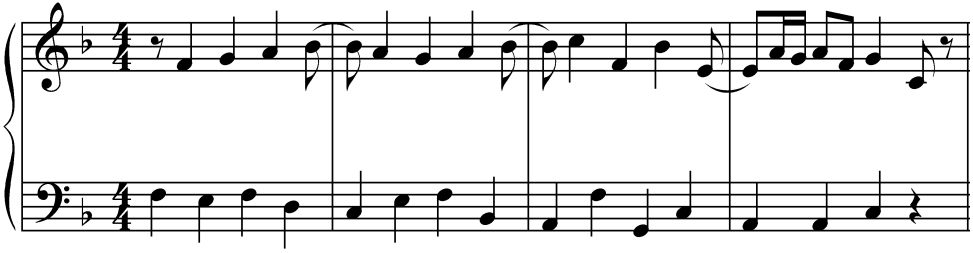

A.

No.19 from *First Term At The Piano* by Béla Bartók

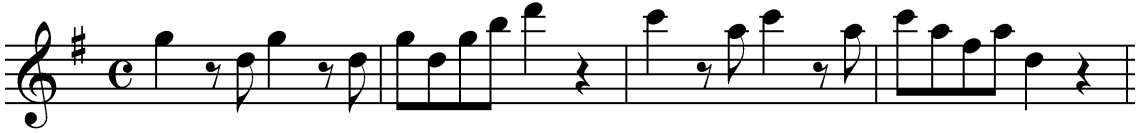

B.

Eine Kleine Nachtmusik, K525 by Wolfgang Amadeus Mozart

7. Choose the names for each symbol. (3x3pts=9)

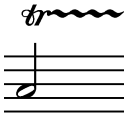

__B___

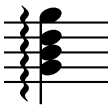

__A___

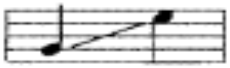

_C____

Choices: A. roll B. trill C. glissando

8. Circle one correct answer in each parenthesis. (2x3pts=6)

Each major key and its parallel minor key share the same

(tonic key signature). They have the (same different) key signature.

Copyright © 2014 by Colorado State Music Teachers Association

Answers – T&S PRACTICE #1 (PIANO)

CSMTA Achievement Day Name : _____ Teacher code: _____

Terms&Signs Level 7 Practice 1 Piano   Score : _____ / 100

1. Identify the following scales. (2x3pts=6)
   Choose from: major scale, minor scale, whole tone scale, chromatic scale.
   Write the name on the blank.

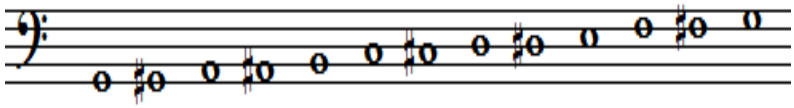

_chromatic scale_____

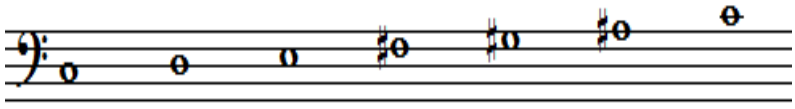

_whole tone scale_____

2.

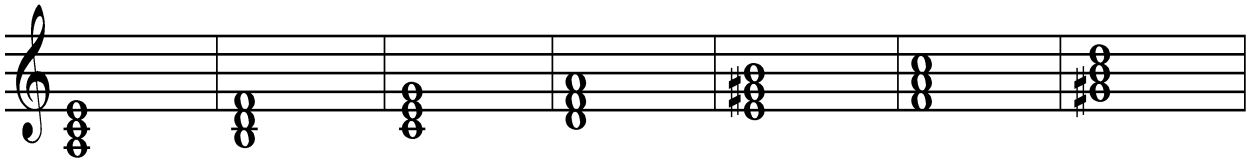

Write the name for the chord built on each scale degree (tonic, dominant, etc.). (12x3pts=36)
   Write the Roman numerals underneath.

tonic	super tonic	mediant	sub dominant	dominant	sub mediant	leading tone
i	ii°	III	iv	V	VI	vii°

3. Match the meanings of the following Italian words. (8x3pts=24)

__G____rallentando	A. in the style of a march
__A____ alla marcia	B. playfully, in a joking manner
__F____ animato	C. 3 strings (release soft pedal)
__E___ cantando	D. heavy, ponderous
__B____ scherzando	E. singing, smooth and flowing
__C____ tre corde	F. animated, with spirit
__D____ pesante	G. growing slower and slower
__H____ tempo primo	H. return to the beginning tempo

Copyright © 2014 by Colorado State Music Teachers Association

Answers – T&S PRACTICE #1 (PIANO)

4.

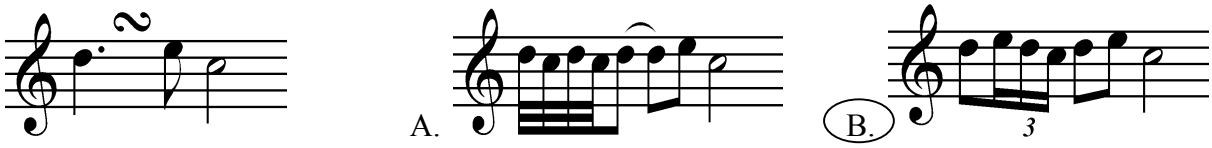

For the symbol below, circle the correct way of playing, A or B. (4)

5. Are these sets of notes enharmonically the same or not? (3x3pts=9)
Circle YES or NO for each set.

C sharp / C flat	A sharp / A flat	E flat / D sharp
YES (NO)	YES (NO)	(YES) NO

6.

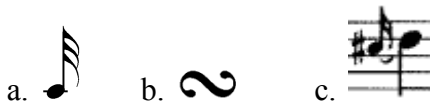

Choose the correct symbols for each term. (3x3pts=9)

Appoggiatura __c___ Turn _b____ 32nd note _a____

7.

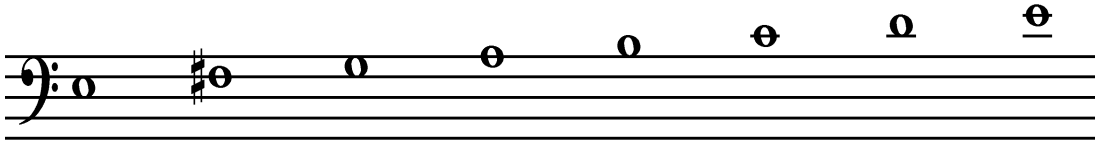

Write a "e natural minor scale," ascending only. (scale 3, pattern 3, total 6)
Write the whole and half step pattern of the natural minor scale.

Pattern _W___ _H___ _W___ _W___ _H___ _W___ _W___

8. How do you change a "natural minor scale" to a "harmonic minor scale"? (3)

Raise the 7th note by a half step.

9.

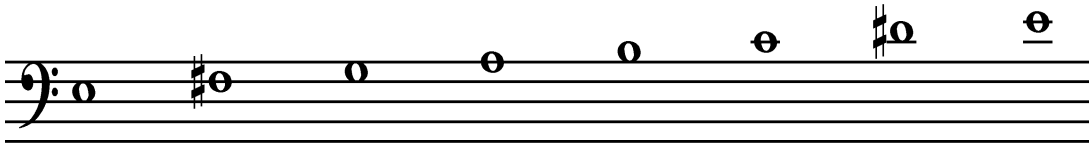

Change the "e natural minor scale" you drew in question 7 above to a "e harmonic minor scale." Use whole notes. (3)

Copyright © 2014 by Colorado State Music Teachers Association

Answers – T&S PRACTICE #1 (PIANO)

CSMTA Achievement Day Name : _____ Teacher code: _____

Terms&Signs Level 8 Practice 1 Piano Page 1 of 2 Score : _____ / 100

1. What are the three types of minor scales? (3x3pts=9)

___natural_____ ___harmonic_____ __melodic_____

2.

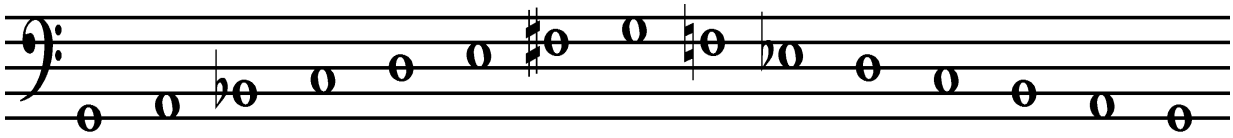

Write a "g melodic minor scale," ascending and descending. Use whole notes. (4)

3. Which of these two musical examples contains a "sequence"? Circle A or B. (3)

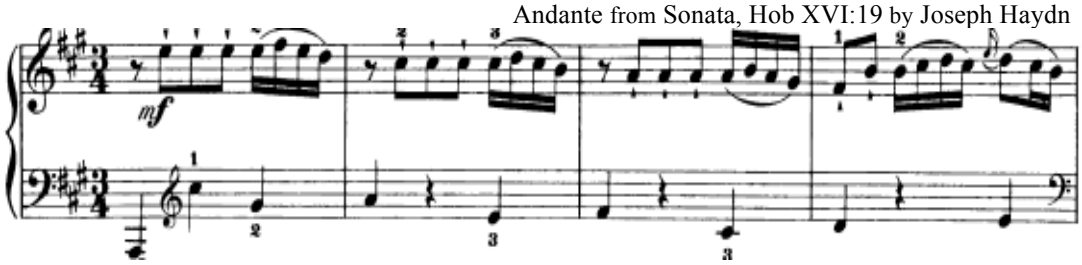

A.

Andante from Sonata, Hob XVI:19 by Joseph Haydn

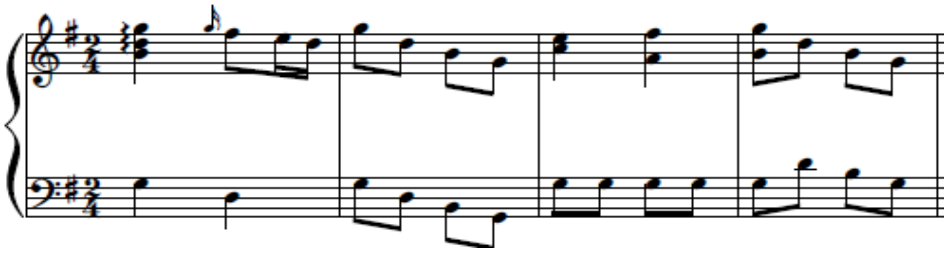

B.

Contredanse, K.15e by Wolfgang Amadeus Mozart

4. Write the missing Roman numerals. (8x3pts=24)

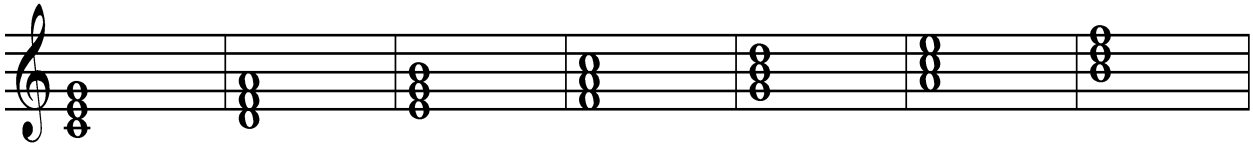

I _ii__ iii _IV__ V vi _vii°_

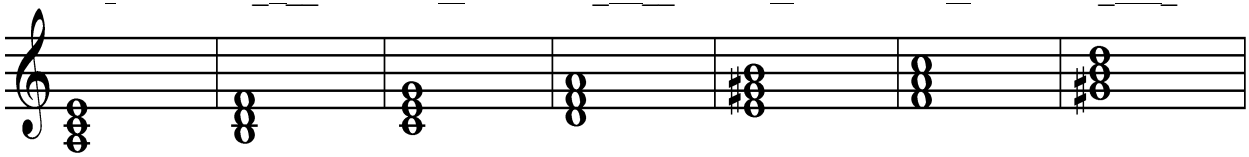

i _ii°__ _III_ iv _V____ _VI___ _vii°_

Copyright © 2014 by Colorado State Music Teachers Association

Answers – T&S PRACTICE #1 (PIANO)

5. Circle the correct answers within the parenthesis to complete the sentences. (4)

A melodic minor scale has an ascending and a descending portion. To make a natural minor scale into a melodic minor, raise the ([3rd and 4th], [6th and 7th]) notes by one half step when ascending, and lower those notes by one half step when descending.

6. Match the meanings of the following Italian words. (8x4pts=32)

__F____ espressivo	A. sustained, prolonged
__G____ leggiero	B. with special emphasis
__C____ semplice	C. simply
__B____ rinforzando	D. dying away
__H____ grazioso	E. brilliant, showy
___E___ brilliante	F. with expression, expressively
___A___ sostenuto	G. light, airy
___D___ smorzando	H. gracefully, elegantly

7. What is the value of the following triplets? Choose the answers. (2x4pts=8)

a. 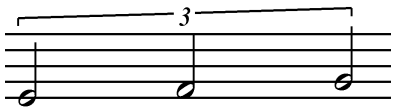

__A_____

b. 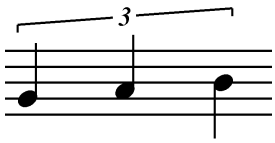

__B_____

answer choices

A. these three notes equal one whole note

B. these three notes equal one half note

8. Choose the correct description for each type of triad. (4x4pts=16)

__C___ diminished triad(°)	A. a major 3rd and a perfect 5th from the root
__B___ minor triad(m)	B. a minor 3rd and a perfect 5th from the root
__A___ major triad(M)	C. similar to a minor triad, except the 5th is lowered by a half step
__D___ augmented triad(+)	D. similar to a major triad, except the 5th note is raised by a half step

Copyright © 2014 by Colorado State Music Teachers Association

Answers – T&S PRACTICE #1 (PIANO)

CSMTA Achievement Day Name : _____ Teacher code: _____

Terms&Signs Level 9 Practice 1 Piano   Score : _____ / 100

1. Write three names of meter type in the boxes marked with ◊. (11x3pts=33)
   Write two names of beat type in the boxes marked with ►.
   Choose the words from below.
   And fill in the boxes A~F with the names that describe the combination of beat type and meter type.

   Word choices : triple, simple, compound, duple, quadruple

Beat	Meter		
	2 beats per measure ◊ duple	3 beats per measure ◊ triple	4 beats per measure ◊ quadruple
divisible into 2 equal parts ► simple	A simple duple	B simple triple	C simple quadruple
divisible into 3 equal parts ► compound	D compound duple	E compound triple	F compound quadruple

2.

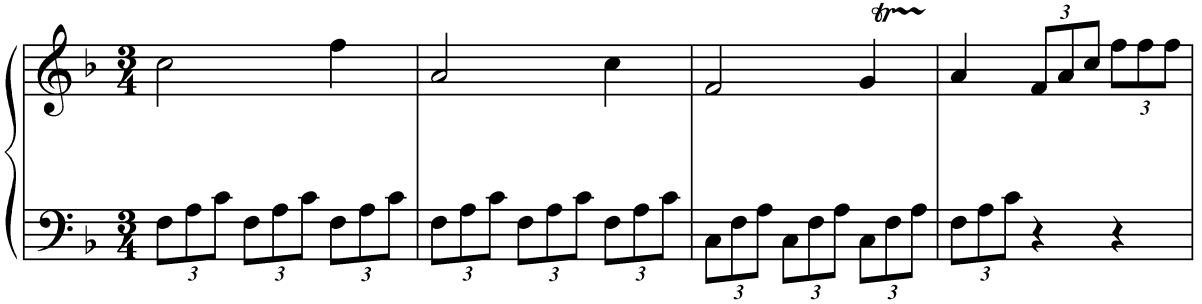

Identify the beat and meter types of the song below. (3)
   Use the letters A~F in the boxes in question 1 above to answer.

Andante from Sonatina, Op.36, No.1 by Muzio Clementi

Answer : __E_____

3. What is this sign? Ped. ✻ _pedal marking_____ (3)

Copyright © 2014 by Colorado State Music Teachers Association

Answers – T&S PRACTICE #1 (PIANO)

4. Define "diatonic scale." (4)

A scale with seven different notes.

5. Which scale is a diatonic scale? Circle A or B. (3)

A.

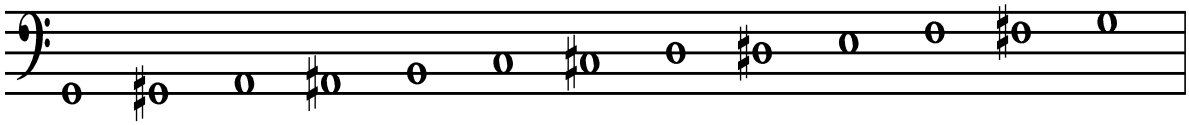

B.

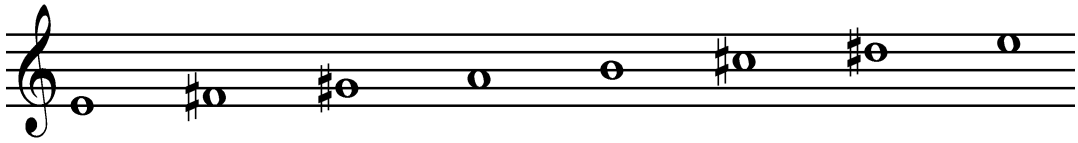

6. Match the following signs with their names and definitions. (4x3pts=12)

	name	definition
♭♭	b	c
𝄪	a	d

name choices

a. double sharp

b. double flat

definition choices

c. Lower a note by one whole step

d. Raise a note by one whole step

7.

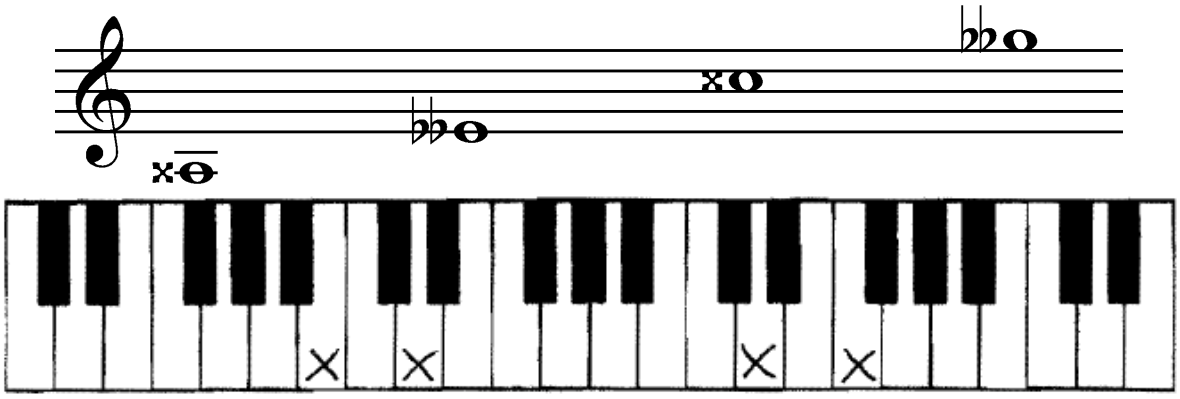

Mark X on the keyboard to show which keys are supposed to be played for the following notes. (4x3pts=12)

↑
Middle C

Copyright © 2014 by Colorado State Music Teachers Association

Answers – T&S PRACTICE #1 (PIANO)

8.

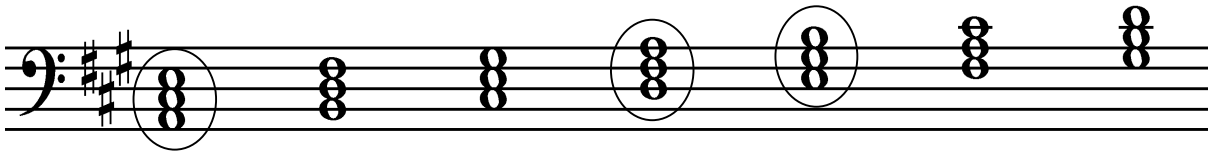

Below is a A major scale with triads in each scale degree. Circle all the primary chords. (3)

9. Match the meanings of the following Italian words. (9x3pts=27)

__H____ non troppo	A. growing softer and slower, decreasing
__D____ attacca	B. in an energetic manner, with energy
__E____ rubato	C. without
__B____energico	D. begin the next section without pause
__G____*fz* (forzando)	E. "robbed," elasticity of pulse
__C____senza	F. but
__I____ legatissimo	G. forcefully, with force
__A____calando	H. not too much
__F____ ma	I. very smoothly and evenly

Copyright © 2014 by Colorado State Music Teachers Association

Answers – T&S PRACTICE #1 (PIANO)

CSMTA Achievement Day Name : _____ Teacher code: _____

Terms&Signs Level 10 Practice 1 Piano   Score : _____ / 100

1. Choose the correct answers. (4x4pts=16)

_A___ Plagal cadence

_D___ Authentic Cadence

_B___ Deceptive cadence

_C___ Half cadence

A. It sounds like an ending. IV→I (Amen cadence)

B. It sounds unexpected. V→anything except I.
vi is most common.

C. It sounds like music is still continuing. I→V

D. It sounds like an ending. V→I

2. Write the name for each modal scale. (7x3pts=21)

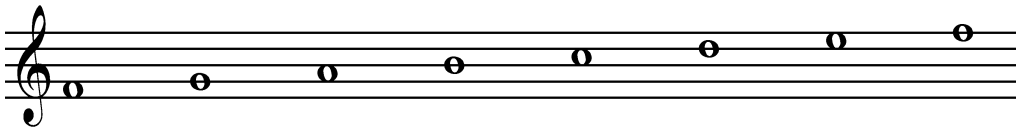

_Lydian_____

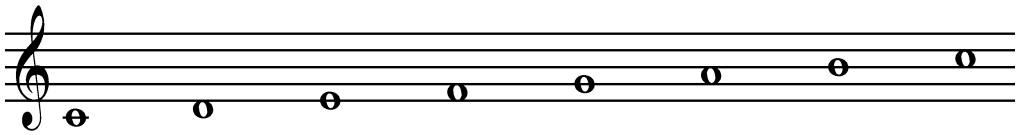

_Ionian_____

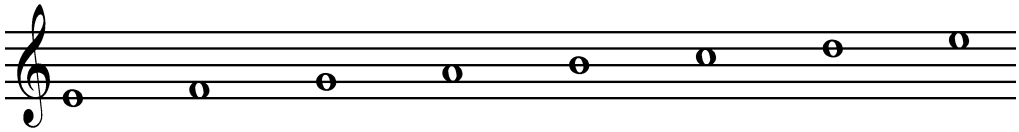

_Phrygian_____

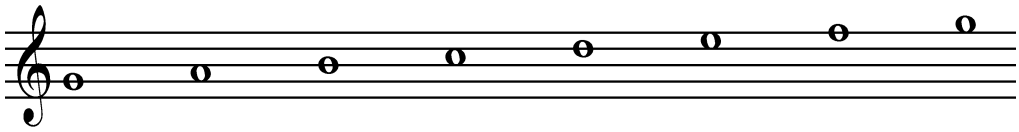

_Mixolydian__

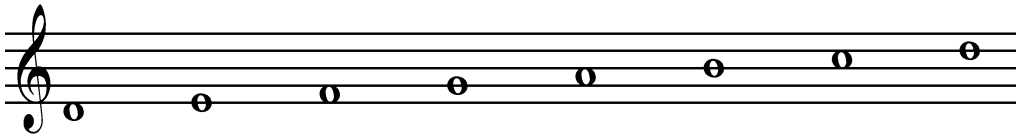

_Dorian_____

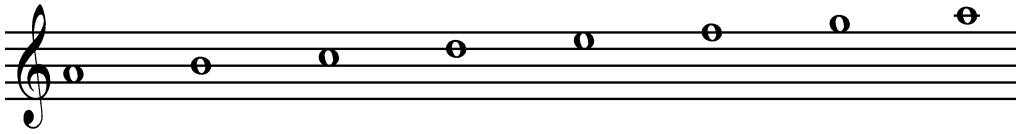

_Aeolian_____

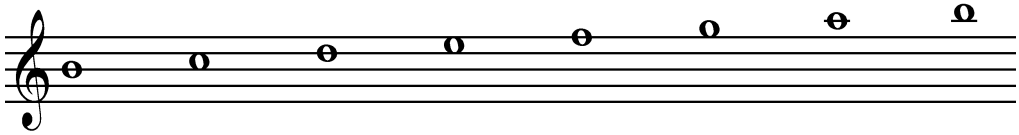

_Locrian_____

Copyright © 2014 by Colorado State Music Teachers Association

Answers – T&S PRACTICE #1 (PIANO)

3. What are the names of three parts or sections of a Sonata-Allegro form? (3x3pts=9)

___Exposition_____	__Development_____	__Recapitulation_____
first section	middle section	last section

4. Define "cadence." (4)

An ending of a phrase, section, or movement._____
The chord progression that provides resolution to a phrase._____

5. Match the meanings of the following Italian words. (10x3pts=30)

__E____ ben (or bene)	A. agitated, excited
__A____ agitato	B. growing slower
__B____ allargando	C. with fire, passionately
__F____ risoluto	D. playfully, merrily
__H____ tranquillo	E. well, good
__I____ L'istesso	F. in a resolute, decided style
__J____ stringendo	G. flying, light, swift
__G____ volante	H. tranquilly, calmly, quietly
__D____ giocoso	I. the same
__C____ con fuoco	J. hastening, accelerating rapidly with a crescendo

6. Match each type of seventh chord to its definition. (5x4pts=20)

_B___ Half-diminished 7th (ø7)	A. minor triad + minor 7th
_E___ Major-minor 7th (Mm7)	B. diminished triad + minor 7th
_A___ Minor 7th (m7)	C. major triad + major 7th
_C___ Major 7th (M7)	D. diminished triad + diminished 7th
_D___ Diminished 7th (°7)	E. major triad + minor 7th

Copyright © 2014 by Colorado State Music Teachers Association

Answers – T&S PRACTICE #1 (PIANO)

CSMTA Achievement Day Name : _____ Teacher code: _____

Terms&Signs Level 11 Practice 1 Piano   Score : _____ / 100

1. Explain "monophony" and "polyphony." (3)

   Monophony is an unaccompanied single line or melody. Polyphony is two or more lines or melodies sounding simultaneously.

2.

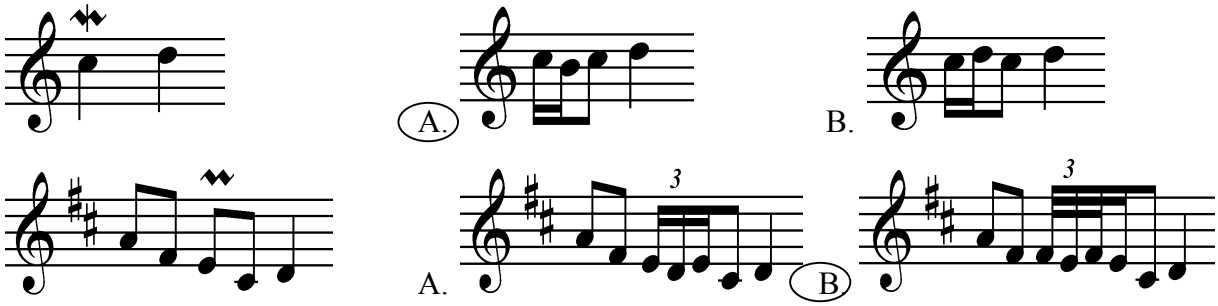

For each symbol, circle the correct way of playing, A or B. (2x3pts=6)

3. Define "modulation." (3)

   The shift (change) of tonal center that takes place within a section or movement (within a composition).

4. Do the following statements describe "modulation" or not? Circle YES or NO. (3x3pts=9)

   a. A piece starts in G major and ends in e minor. --------- YES NO

   b. The first section of a sonata starts in A major, and ends in E major. --------- YES NO

   c. The first movement of a symphony is in F major. The second movement is in B flat major.----- YES NO

5. Define "non-chord tone." (3)

   The tone that doesn't belong to the chord.

Copyright © 2014 by Colorado State Music Teachers Association

Answers – T&S PRACTICE #1 (PIANO)

6.

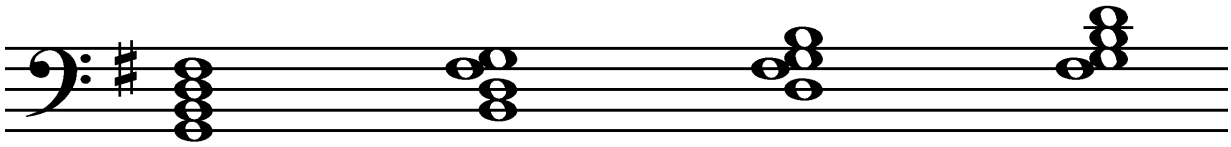

Write the figured bass symbols for the G major 7th chords and its inversions. (4x3pts=12)

root	1st inversion	2nd inversion	3rd inversion
	6	4	4
__7___	__5_____	__3___	__2____

7. Fill in the blanks. (4x4pts=16)

The middle section of a Sonata-Allegro form is called _development__.

The cadence with the progression of "V→I" is called a _authentic_____ cadence.

The major 7th chord is made of a major triad and a _major____ 7th.

The modal scale played 'E-F-G-A-B-C-D-E' is called __Phrygian_____ .

8. Match the meanings of the following words. (9x4pts=36)

__G____ largamente	A. very
__I____ ritmico, ritmo	B. as much
__F____ il tema	C. exact, correct tempo
__D____ sotto voce	D. in an undertone, with a subdued sound, "half voice"
__E____ marziale	E. march-like
__A____ assai	F. the theme
__C____ tempo giusto	G. largely, broadly
__B____ tanto	H. dying away
__H____ perdendosi	I. rhythmically

9.

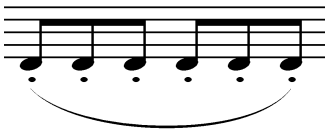

What is the term when notes have a slur AND staccato marks? (2x3pts=6)

__portato_____

How is it played? __Play slightly detached within a slur._____

Copyright © 2014 by Colorado State Music Teachers Association

Answers – T&S PRACTICE #1 (PIANO)

10. What does "counterpoint" ("contrapuntal") mean? (3)

Two or more equally important lines sounding together.

11. Which music example has more counterpoint? Circle A or B. (3)

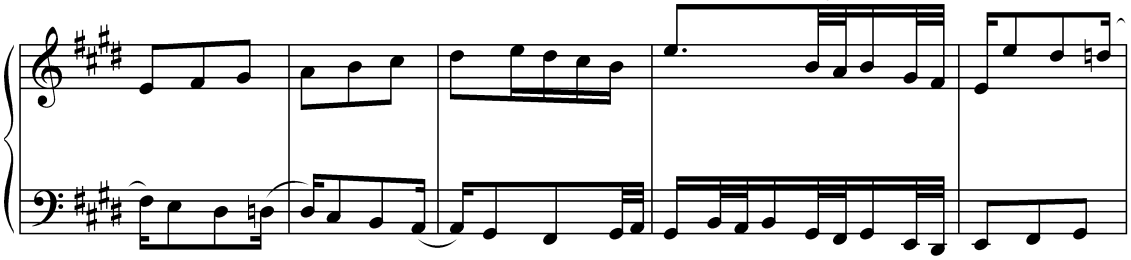

A.

Two Part Invention No.6, BWV777 by Johann Sebastian Bach

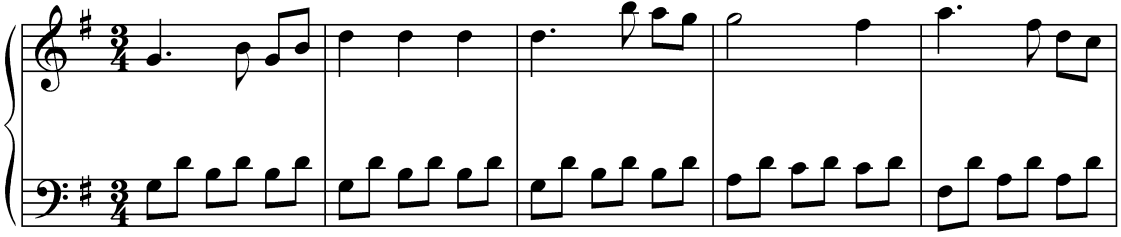

B.

Allegretto from Sonatina, Op.55, No.2 by Friedrich Kuhlau

Copyright © 2014 by Colorado State Music Teachers Association

Answers – T&S PRACTICE #1 (PIANO)

CSMTA Achievement Day Name : _____ Teacher code: _____

Terms&Signs Level 12 Practice 1 Piano   Score : _____ / 100

1. For each non-chord tone, select the correct definition and write the letter on the line. (4x3pts=12)

_C___ passing tone _D___ neighboring tone

_A___ appoggiatura _B___ suspension

A. A tone that is approached by a leap and left by a step.
B. A chord tone that is suspended to the next chord, then goes down by a step.
C. A tone that is approached by step and left by a step in the same direction.
D. A tone that is approached by step and left by a step in opposite direction.

2. For the following Italian words, select the correct definition and write the letter on the line. (5x4pts=20)

__A____ affettuoso A. with affection, very expressively

__D____ con sordina B. an alternate version

__B____ ossia C. as if, nearly

__E_____ poi D. with mute

__C____ quasi E. then, thereafter

3.

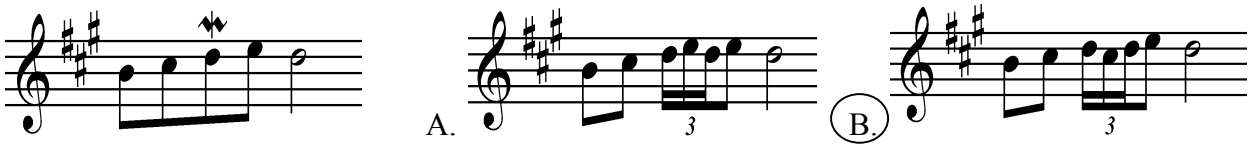

Circle A or B for the correct way of playing the mordent below. (3)

4.

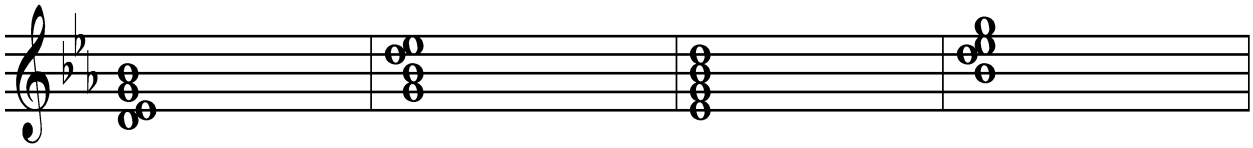

Write the inversion symbols for the 7th chords below. (3x3pts=9)

Ex. 4/2 __6/5_____ __7_____ __4/3_____

Copyright © 2014 by Colorado State Music Teachers Association

Answers – T&S PRACTICE #1 (PIANO)

5. For the following French words, select the correct definition and write the letter on the line. (8x3pts=24)

__D____ peu a peu	A. very
__C____ mouvement (or Au Mouvt)	B. slow down (rallentando)
__B____ Cédez	C. back to the original tempo (a tempo)
__F____ m.g. (main gauche)	D. little by little
__G____ m.d. (main droite)	E. without
__E____ sans	F. left hand
__H____ dans	G. right hand
__A____ très	H. with

6. Select the correct definition for each type of modulation and write the letter on the line. (3x4pts=12)

_B___ Direct modulation

_A___ Common chord modulation

_C___ Monophonic modulation

A. A chord that is common to both keys is used.
B. A phrase ends in one key, and the next phrase starts in a different key.
C. A single line is used to connect the end of one key to the beginning of another.

7. What do the following German words mean? (2x4pts=8)

Dur ___major_____ Moll ___minor_____

8. Are the following sentences true or false? Circle one. (3x4pts=12)

a. If a piece starts in C major and ends in F major, a modulation has occurred. (True) False
b. The first section of sonata form is called exposition. (True) False
c. "Tempo giusto" means "exact, correct tempo." (True) False

Copyright © 2014 by Colorado State Music Teachers Association